Transformation - rotation

Name:	Class:	Date:

Mark	/ 10	%

1)

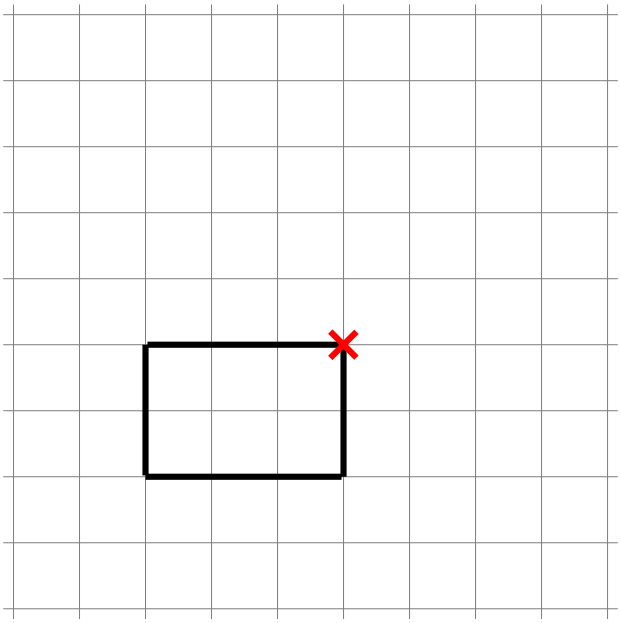

Rotate the shape 90° clockwise about the centre marked with a cross.

[1]

2)

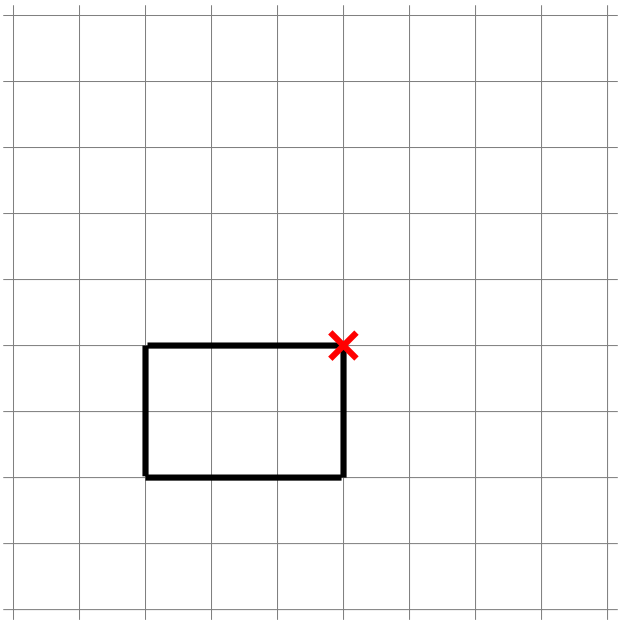

Rotate the shape 90° clockwise about the centre marked with a cross.

[1]

Copyright Mathster.com 2014. Licensed by Your School with permission to redistribute

3)

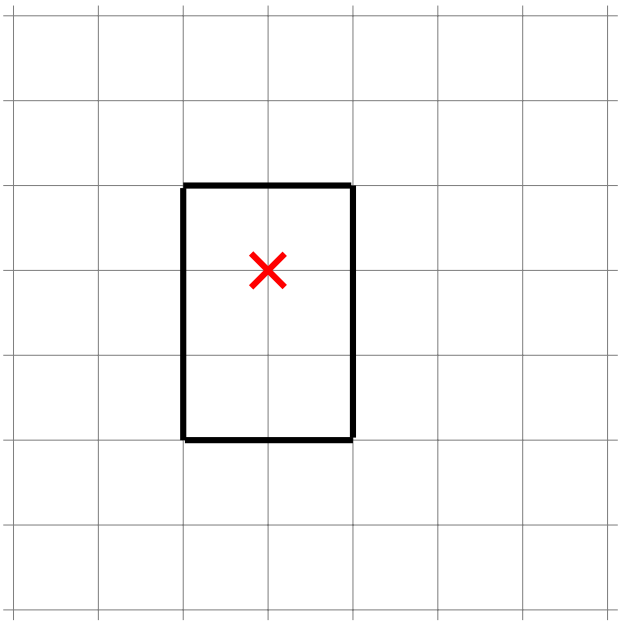

Rotate the shape 90° clockwise about the centre marked with a cross.

[1]

4)

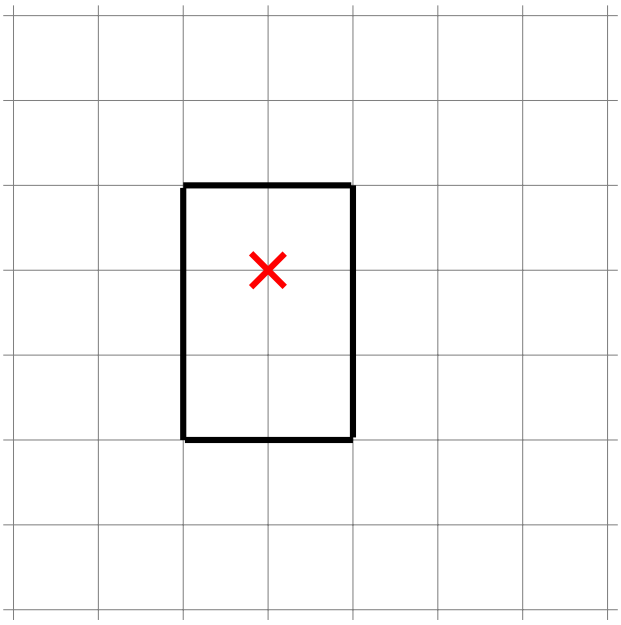

Rotate the shape 90° anti-clockwise about the centre marked with a cross.

[1]

Copyright Mathster.com 2014. Licensed by Your School with permission to redistribute

5)

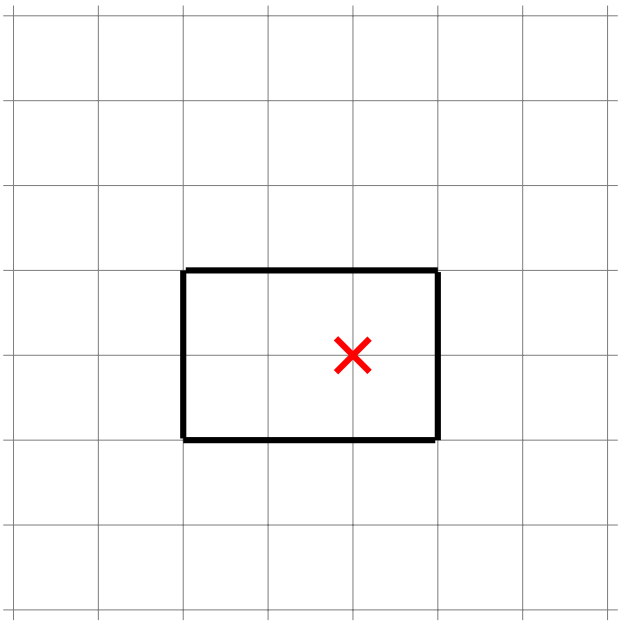

Rotate the shape 90° clockwise about the centre marked with a cross.

[1]

6)

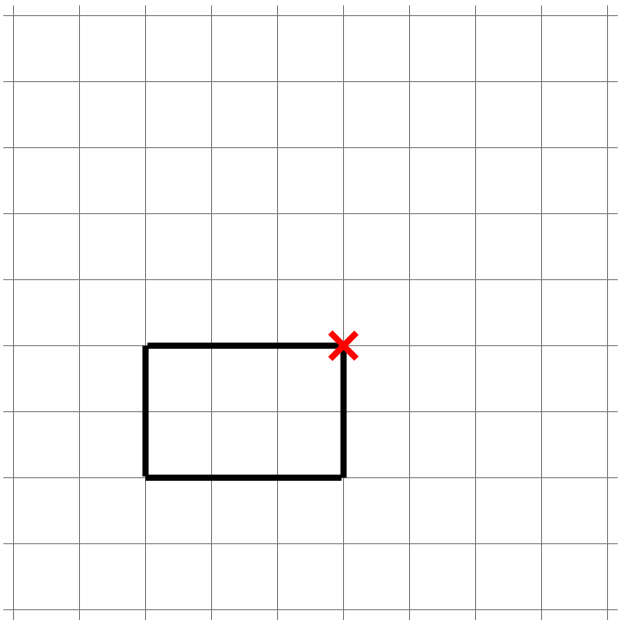

Rotate the shape 90° clockwise about the centre marked with a cross.

[1]

Copyright Mathster.com 2014. Licensed by Your School with permission to redistribute

7)

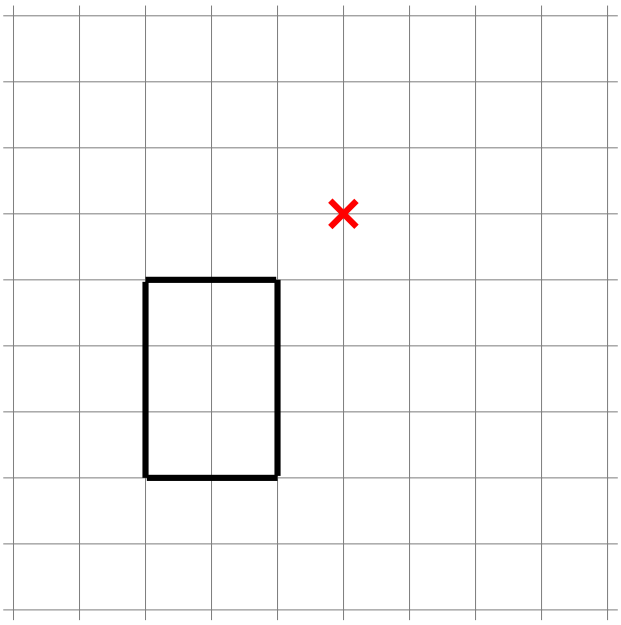

Rotate the shape 90° anti-clockwise about the centre marked with a cross.

[1]

8)

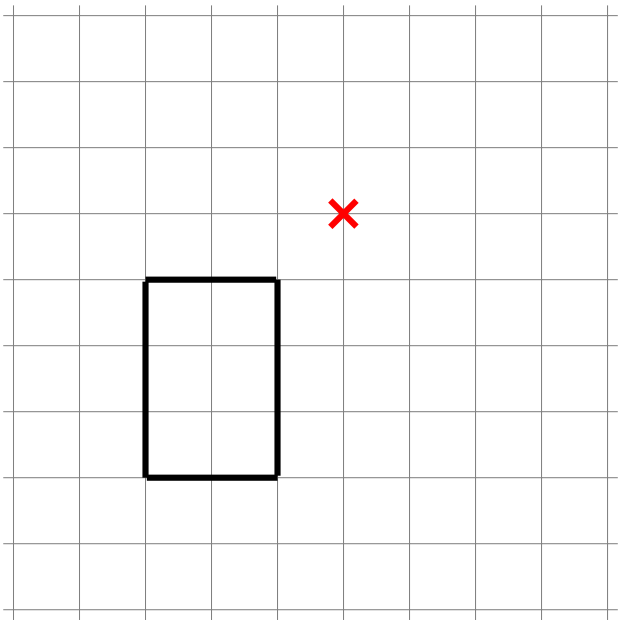

Rotate the shape 90° anti-clockwise about the centre marked with a cross.

[1]

Copyright Mathster.com 2014. Licensed by Your School with permission to redistribute

9)

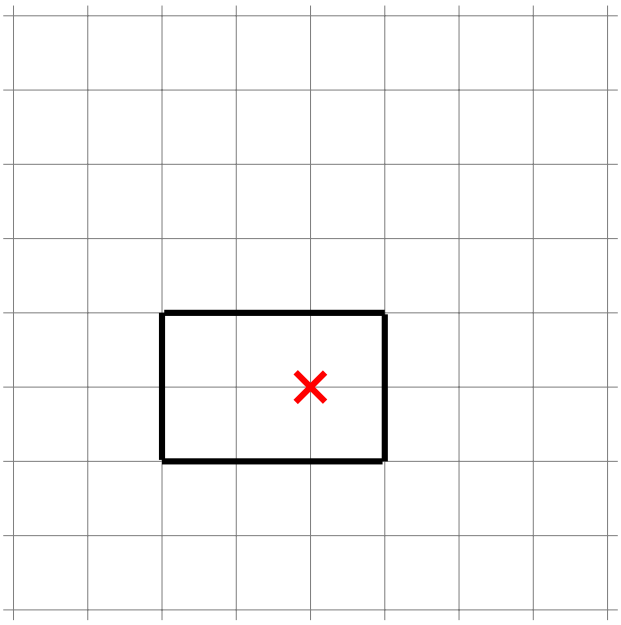

Rotate the shape 180° about the centre marked with a cross.

[1]

10)

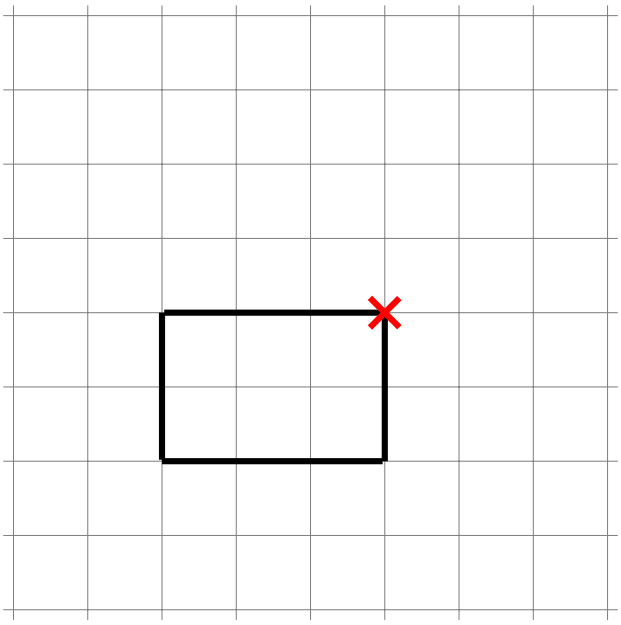

Rotate the shape 180° about the centre marked with a cross.

[1]

Copyright Mathster.com 2014. Licensed by Your School with permission to redistribute

Solutions for the assessment Transformation - rotation

1)

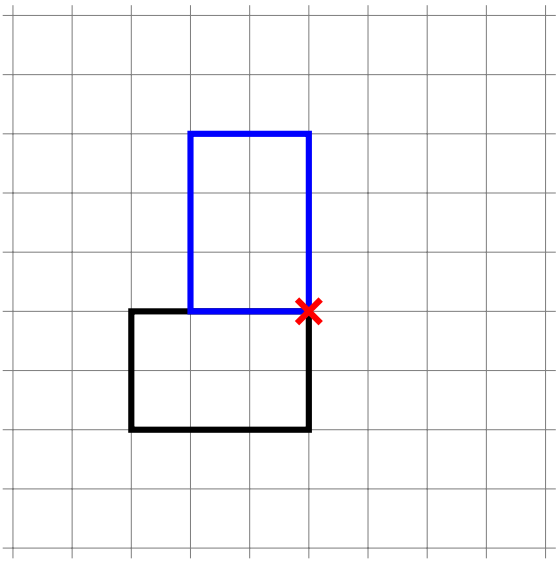

2)

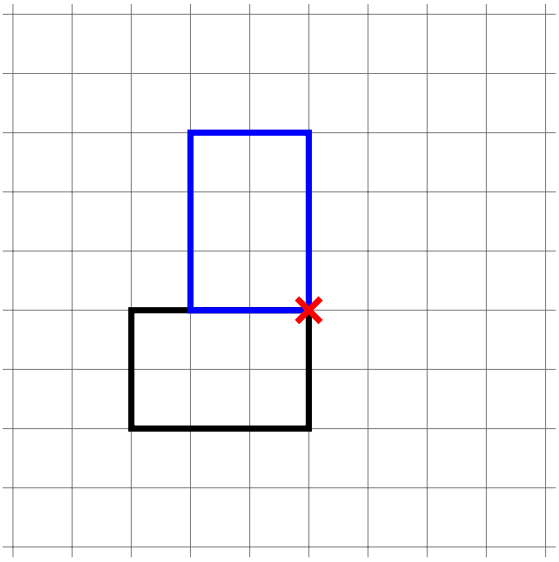

Copyright Mathster.com 2014. Licensed by Your School with permission to redistribute

3)

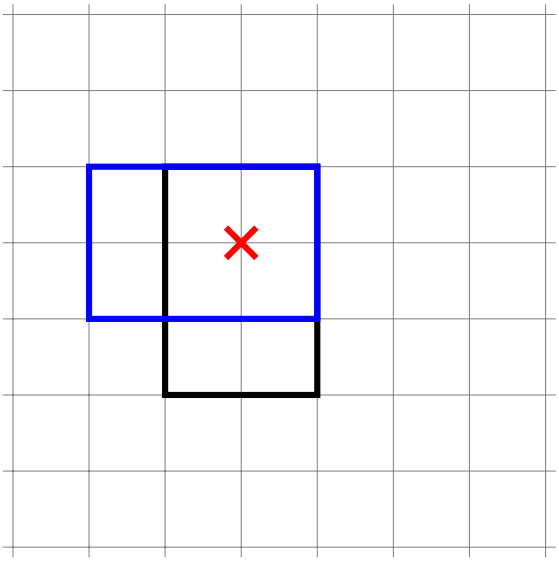

4)

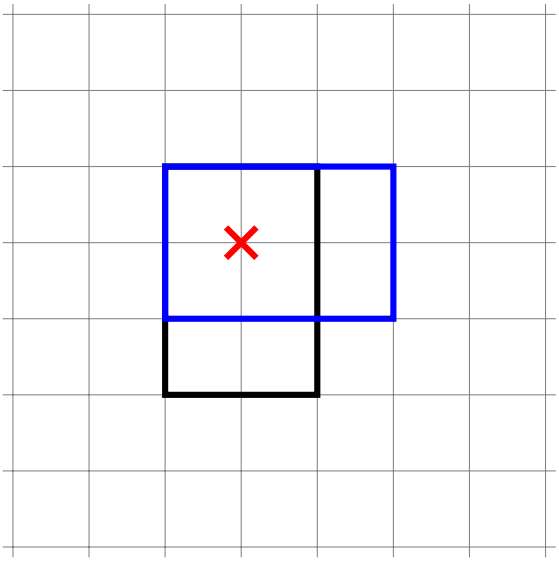

5)

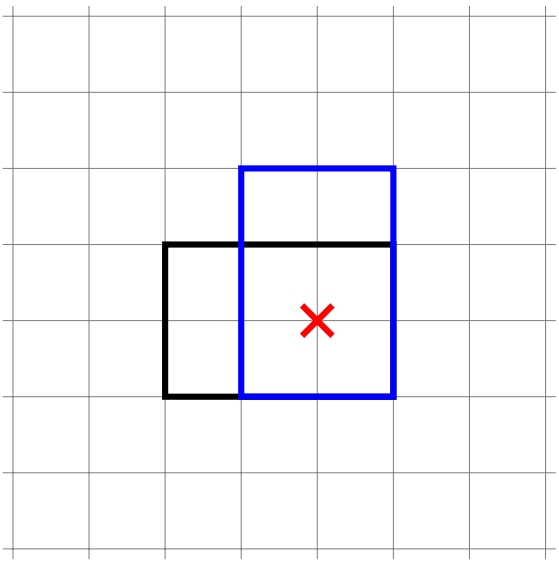

Copyright Mathster.com 2014. Licensed by Your School with permission to redistribute

6)

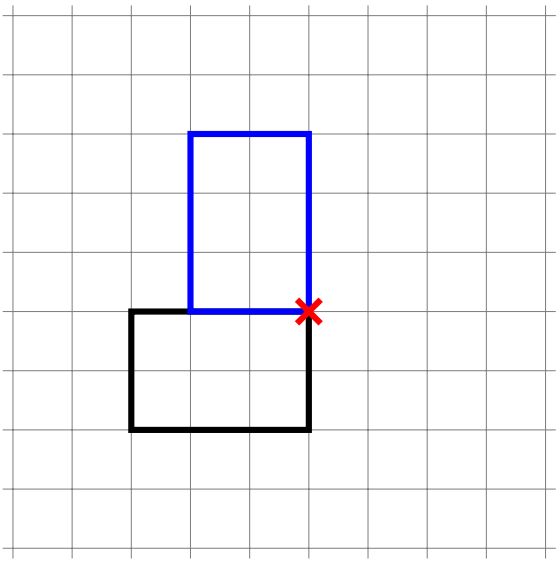

7)

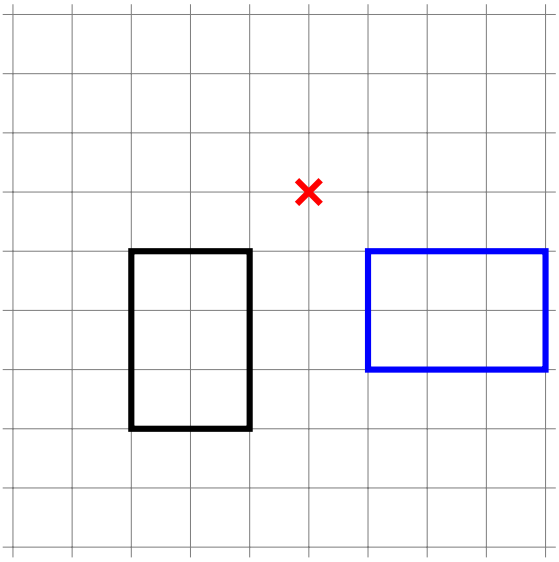

8)

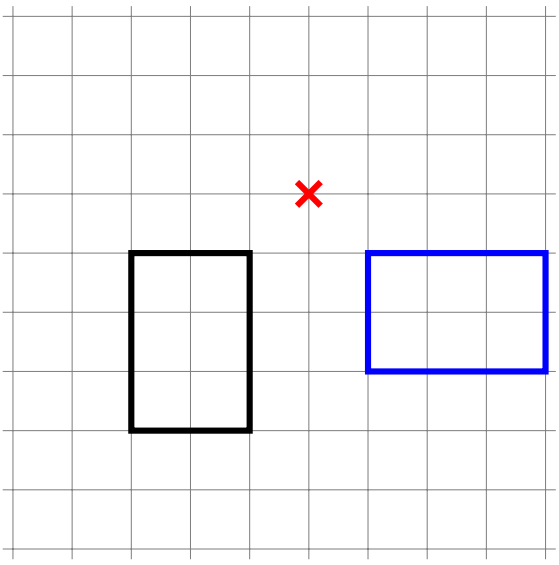

Copyright Mathster.com 2014. Licensed by Your School with permission to redistribute

9)

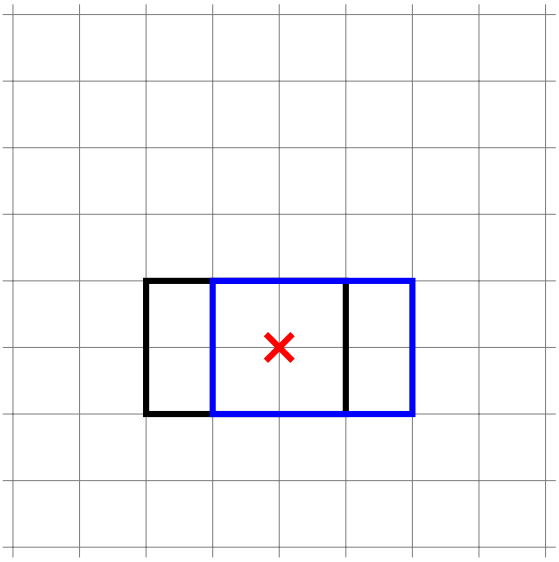

10)

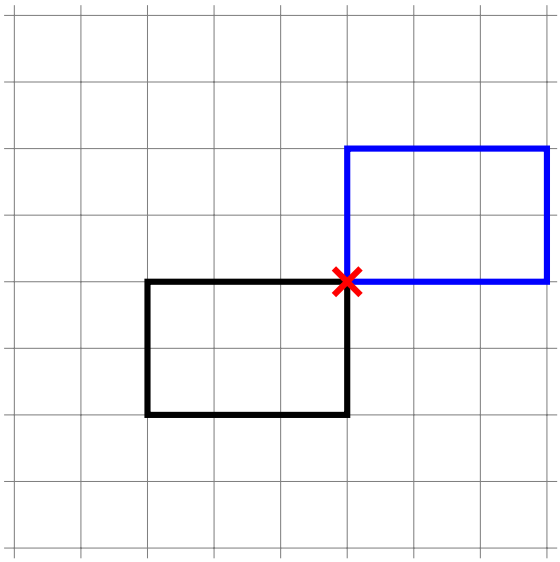

Copyright Mathster.com 2014. Licensed by Your School with permission to redistribute